Bandstructure of Graphene and Carbon Nanotubes: An Exercise in Condensed Matter Physics

developed by Christian Schönenberger, April 2000, corrected 2015

1 Introduction

This is an example for the application of the LCAO method to bandstructure calculation. We will apply this method to a two-dimensional sheet of graphite, called graphene, and carbon nanotubes, which are slices of graphene rolled into a seamless cylinder. Graphene and carbon nanotubes (CN) have peculiar electronic properties, which can be derived by the LCAO method (also called tight-binding method).

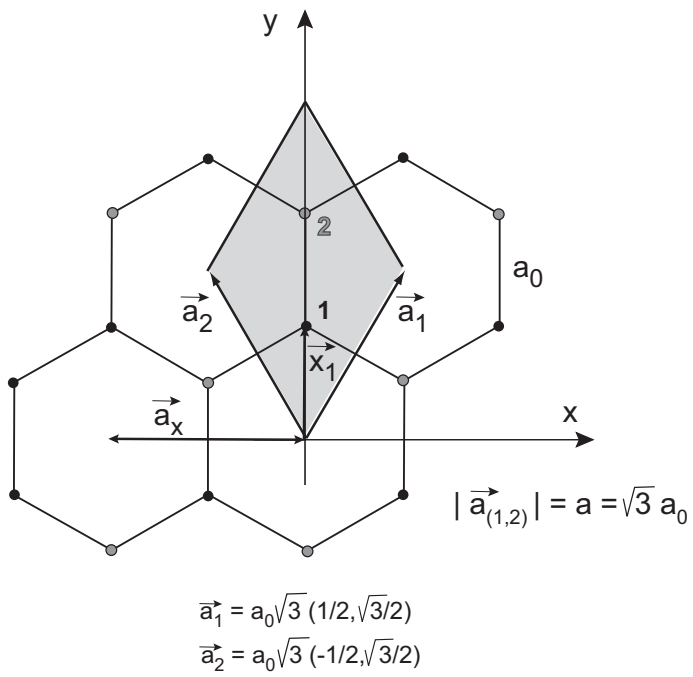

Graphene is a single sheet of carbon atoms arranged in the well known honeycomb structure. This lattice is shown in Fig. 1. Carbon has four valence electrons, of which three are used for the sp^2 bonds. This exercise is concerned with the bandstructure of the fourth electrons. Chemists refer to this band as the π band. Thinking in terms of atomic orbitals this fourth electron is in a p_z orbital. Note, there are two such electrons per unit-cell. Hence, there will be two π-bands (the π and $\pi^\star$ bands). The even number of electrons per unit-cell makes this example very interesting because we do not know a priori whether the material will be metallic or semiconducting.

Refering to Fig. 1 the lattice vectors can be written as:

$$\begin{aligned} \vec{a}_1 &= a_0\sqrt{3}\left(1/2, \sqrt{3}/2\right) \\ \vec{a}_2 &= a_0\sqrt{3}\left(-1/2, \sqrt{3}/2\right) \end{aligned} \tag{1}$$

in the (x, y) basis and with a_0 denoting the nearest neighbor distance, $a_0 = 1.42\,\text{Å}$. The p_z atomic-orbitals are oriented perpendicular to the plane and are rotational symmetric around the z-axis.

2 LCAO Bandstructure of Graphene

We start with the following Ansatz for the wavefunction:

$$\psi_{\vec{k}} = \sum_{\vec{R}\in G} e^{i\vec{k}\cdot\vec{R}}\phi(\vec{x} - \vec{R})\,, \tag{2}$$

Figure 1: Lattice of graphene. Carbon atoms are located at each crossings and the lines indicate the chemical bonds, which are derived from sp^2-orbitals. Also shown are the primitive lattice vectors $\vec{a}_{1,2}$ und the unit-cell (shaded). There are two carbon atoms per unit-cell, denoted by 1 and 2.

where G denotes the set of lattice vectors. According to the construction, this is a Bloch wave. Such a representation is also called *Wannier function*. $\phi(\vec{x})$ are the atomic wavefunctions, i.e. the p_z atomic orbitals. Now, we have to take into account that there are two such orbitals per unit-cells. We call these functions ϕ_1 and ϕ_2, where the index refers to the resepctive carbon atoms. It is important to remember that the LCAO approximation assumes that the atomic wave-functions are well localized at the position of the atom. The total function ϕ is a linear combination of ϕ_1 and ϕ_2:

$$\phi(\vec{x}) = b_1\phi_1(\vec{x}) + b_2\phi_2(\vec{x}) = \sum_n b_n\phi_n \tag{3}$$

Next, we consider the Hamiltonian for a single electron in the atomic potential given by all the carbon atoms:

$$H = \frac{\vec{p}^2}{2m} + \sum_{\vec{R}\in G}\Big(V_{at}(\vec{x}-\vec{x}_1-\vec{R}) + V_{at}(\vec{x}-\vec{x}_2-\vec{R})\Big) \tag{4}$$

Recall that $\vec{x}_{1,2}$ denote the position of the two carbon atoms within the unit-cell. Applying for example ϕ_1 to this Hamiltonian results in:

$$H\phi_1 = \epsilon_1\phi_1 + \left(\sum_{\vec{R}\neq 0}\Big(V_{at}(\vec{x}-\vec{x}_1-\vec{R}) + V_{at}(\vec{x}-\vec{x}_2-\vec{R})\Big) + V_{at}(\vec{x}-\vec{x}_2)\right)\phi_1 \tag{5}$$

Here ϵ_1 is the eigenvalue for the atomic p_z state. The second part to the right of this equation looks very ugly, so we abbreviate it by $\Delta U_1 \phi_1$. It is important to realize that this product is small, because ΔU_1 is small in the vicinity of atom 1 and ϕ_1 is small everywhere away from location 1. With this abbreviation we have the following two equations, which are the starting point of the LCAO calculation:

$$H\phi_{1,2} = (\epsilon_{1,2} + \Delta U_{1,2})\phi_{1,2} \tag{6}$$

This can be further simplified by noting that $\epsilon_1 = \epsilon_2$ and that we are free to set the zero of energy. We choose $\epsilon_{1,2} = 0$. Therefore:

$$H\phi_1 = \Delta U_1 \phi_1 \text{ and } H\phi_2 = \Delta U_2 \phi_2 \tag{7}$$

We need to solve the Schrödinger equation:

$$H\psi_{\vec{k}} = E(\vec{k})\psi_{\vec{k}} \tag{8}$$

Since there are two parameters, b_1 and b_2, two equations are required for this eigenvalue problem. They are simply given by projecting ψ on to the two states ϕ_1 and ϕ_2. Show that:

$$E(\vec{k})\langle\phi_j|\psi\rangle = \langle\phi_j|\Delta U_j|\psi\rangle \tag{9}$$

Calculate the terms $\langle\phi_1|\psi\rangle$ and $\langle\phi_2|\psi\rangle$. Assume that only nearest-neighbor overlap integrals have to be taken into account. For example, $\int \phi_1^\star \phi_2$ is non-zero as is $\int \phi_1^\star(\vec{x})\phi_2(\vec{x} - \vec{a}_1)$, see Fig. 1 We obtain the two equations:

$$\begin{aligned}\langle\phi_1|\psi\rangle &= b_1 + b_2\left(\int \phi_1^\star\phi_2\right)\left(1 + e^{-i\vec{k}\cdot\vec{a}_1} + e^{-i\vec{k}\cdot\vec{a}_2}\right)\\ \langle\phi_2|\psi\rangle &= b_2 + b_1\left(\int \phi_2^\star\phi_1\right)\left(1 + e^{i\vec{k}\cdot\vec{a}_1} + e^{i\vec{k}\cdot\vec{a}_2}\right)\end{aligned} \tag{10}$$

We will assume that the overlap integral is real:

$$\gamma_0 = \int \phi_1^\star\phi_2 \in \mathbf{R} \tag{11}$$

In the next step we need to calculate $\langle\phi_j|\Delta U_j|\psi\rangle$. Again, only on-site and nearest-neighbor overlap integrals will be considered. Furthermore, you can use the abreviation:

$$\gamma_1 = \int \phi_1^\star \Delta U_1 \phi_2 = \int \phi_2^\star \Delta U_2 \phi_1 \tag{12}$$

The two integrals are equal because interchanging the indicies should not matter due to symmetry and $\gamma_1 \in \mathbf{R}$. We arrive at the following two equations:

$$\begin{aligned}\langle\phi_1|\Delta U_1|\psi\rangle &= b_2\gamma_1\left(1+e^{-i\vec{k}\cdot\vec{a}_1}+e^{-i\vec{k}\cdot\vec{a}_2}\right)\\ \langle\phi_2|\Delta U_1|\psi\rangle &= b_1\gamma_1\left(1+e^{i\vec{k}\cdot\vec{a}_1}+e^{i\vec{k}\cdot\vec{a}_2}\right)\end{aligned} \tag{13}$$

Putting everything together, i.e. Eq. (9), (10) and (13), and using the abbreviation

$$\alpha(\vec{k}) = 1+e^{-i\vec{k}\cdot\vec{a}_1}+e^{-i\vec{k}\cdot\vec{a}_2}\,, \tag{14}$$

the eigenvalue problem is finally formulated as:

$$\begin{pmatrix} E(\vec{k}) & \alpha(\gamma_0 E(\vec{k})-\gamma_1) \\ \alpha^\star(\gamma_0 E(\vec{k})-\gamma_1) & E(\vec{k}) \end{pmatrix}\begin{pmatrix} b_1 \\ b_2 \end{pmatrix} = \begin{pmatrix} 0 \\ 0 \end{pmatrix} \tag{15}$$

For $\gamma_0 = 0$ and $\gamma_1 = 0$ the solution is simply $E(\vec{k}) = 0$, as it should be. The dispersion relation $E(\vec{k})$ is obtained from Eq. 15 in the standard way by putting the determinant to zero. Try to express $E(\vec{k})$. Make use of the fact that γ_0 is small. If the latter is used, one obtains (as an approximation) the very simple dispersion relation

$$E(\vec{k}) = \pm\gamma_1\left|\alpha(\vec{k})\right| \tag{16}$$

Calculate the magnitude of α. One obtaines:

$$E(\vec{k}) = \pm\gamma_1\sqrt{3+2cos(\vec{k}\cdot\vec{a}_1)+2cos(\vec{k}\cdot\vec{a}_2)+2cos(\vec{k}\cdot(\vec{a}_2-\vec{a}_1))} \tag{17}$$

This result is often expressed in a different form by using the (x, y) components for $\vec{k}$, see Fig. 1. Show that:

$$E(k_x,k_y) = \pm\gamma_1\sqrt{1+4cos\left(\frac{\sqrt{3}ak_y}{2}\right)cos\left(\frac{ak_x}{2}\right)+4cos^2\left(\frac{ak_x}{2}\right)} \tag{18}$$

a is the lattice constant, i.e. $a = \sqrt{3}a_0$.

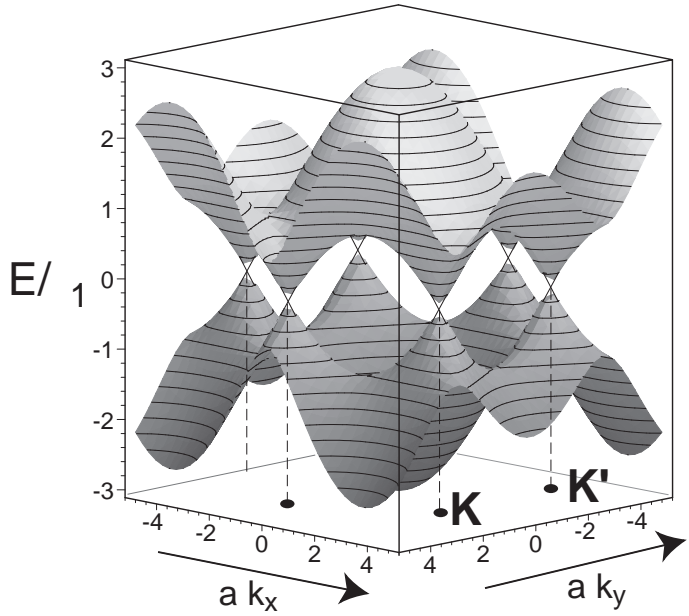

Figure 2: LCAO-bandstructure of graphene.

As an next exercise, plot this function using Maple or Mathematica. Discuss the bandstructure and try to answer the question whether graphene is a metal or a semiconductor. Recall, there are two valence electrons per unit-cell. Where is the Fermi energy?

Discuss the eigenspace at $\vec{k} = 0$. From Eq. 15 we obtain: $b_2 = \pm b_1$, so that $\phi = (\phi_1 \pm \phi_2)/\sqrt{2}$ with the plus sign valid for $E > 0$ and the minus sign for $E < 0$. The symmetric combination (i.e. $E > 0$) corresponds to the antibonding state and the the asymmetric combination to the bonding one.

3 Reciprocal Lattice of Graphene and the $\vec{K}$-Point

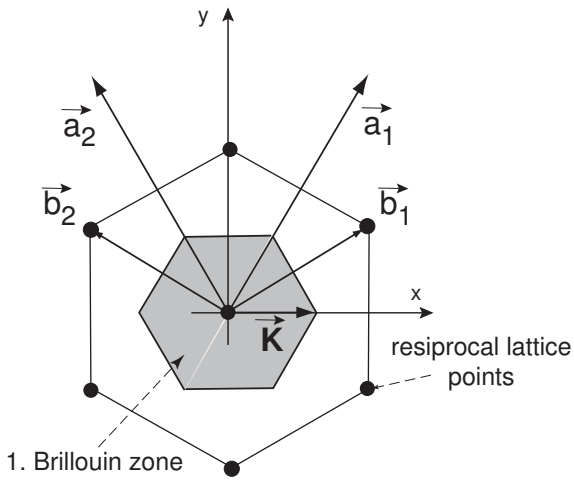

Figure 3: Reciprocal lattice of graphene with the 1st Brillouin zone (shaded). $\vec{b}_1$ and $\vec{b}_2$ are the primitive lattice vectors.

Draw the reciprocal lattice, the primitive vectors $\vec{b_1}$ and $\vec{b_2}$ and the 1. Brillouin zone (BZ). The BZ is hexagonal. There are six corner points located at the BZ boundary. These points are called K-points.

Show that

$$|\vec{b}_{1,2}| = \frac{4\pi}{3a_0} \tag{19}$$

In Fig. 3 one K-point is shown with its respective wavevector $\vec{K}$ pointing along the x-axis. Show that

$$\vec{K} = \frac{4\pi}{3\sqrt{3}a_0}\vec{e}_x \tag{20}$$

Use this result to prove that

$$E(\vec{K}) \; = \; 0 \tag{21}$$

Once again the question, how large is E_F?

The eigenvalue is zero for all K-points, but how large is the dimension of the Eigenraum? In order to answer this question, one has to have a look at Eq. 15. The answer is simple: The 'Eigenraum' is $\mathbf{C}^2$, i.e. b_1 and b_2 can be choosen arbitrarily. It is common practice (also in

view of the symmetry of the states at $\vec{k} = 0$) to use normalized symmetric and antisymmetric wavefunctions. If $p_z(\vec{x})$ is the atomic p_z orbital, then we can write $\phi_{1,2}(\vec{x}) = p_z(\vec{x} - \vec{x}_{1,2})$. The symmetric ϕ_s and antisymmetric ϕ_a wavefunctions are:

$$\phi_{s,a} = \frac{1}{\sqrt{2}} \left(p_z(\vec{x} - \vec{x}_1) \pm p_z(\vec{x} - \vec{x}_2) \right) \tag{22}$$

There are two *degenerate* wavefunctions at $\vec{k} = \vec{K}$:

$$\psi_{\vec{K},(s,a)}(\vec{x}) = \sum_{\vec{R} \in G} e^{i\vec{K}\cdot\vec{R}} \phi_{(s,a)}(\vec{x} - \vec{R}) \tag{23}$$

The symmetric wavefunction is called the 'antibonding' state and the antisymmetric one is the 'bonding' state. However, at $\vec{K}$ these two states are degenerate. Therefore, this distinction is unimportant here.

4 Carbon Nanotubes

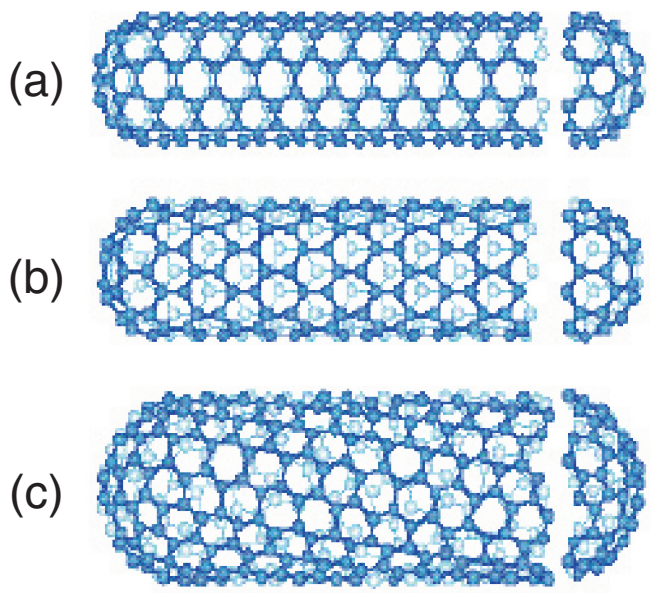

Figure 4: (a) shows a so-called *armchair* carbon nanotube, (b) a *zig-zag* tube, and (d) a general *chiral* tube.

The following figure, Fig. 4, shows the structure of carbon nanotubes. Fig. 4(a) is a so-called 'armchair' tube. This special type of nanotube is obtained from a slice of graphene cut along the x-axis and then rolled into a seamless cylinder in the y direction. Hence, the tube axis is in the x direction. Since nanotubes are seamless objects, the wavefunctions have to obey periodic boundary conditions around the circumference.

The next task is to obtain the one-dimensional bandstructure for an armchair nanotube (NT) using the two-dimensional bandstructure of graphene. The latter has to be sublemented by

periodic boundary conditions. The armchair NT is obtained by cutting out a slice from the graphene sheet oriented parallel to the x-axis. The slice has a width, which can be expressed as the length of the so-called wrapping vector $\vec{w}$ oriented perpendicular to the tube axis. For an armchair NT, the wrapping vector is of the form:

$$\vec{w} = N(\vec{a}_1 + \vec{a}_2) \tag{24}$$

where N is an integer. Usually, this is also denoted as an (N, N) tube, because the wrapping vector is equal to N times $\vec{a}_1$ plus N times $\vec{a}_2$. Due to the periodic boundary conditions along the y-direction, the wavevector component k_y is quantized. Show that

$$k_y(m) = m\frac{2\pi}{N\sqrt{3}a}\ , m \in \mathbf{Z} \tag{25}$$

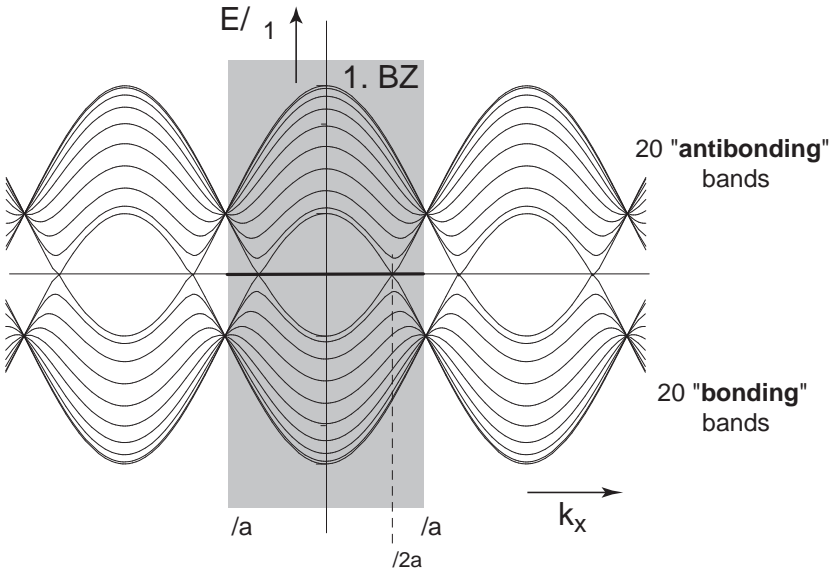

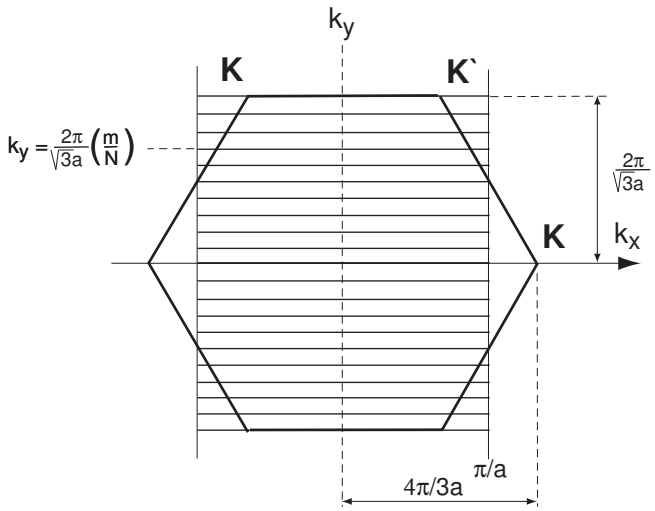

The NT is one-dimensional. What is the lattice constant for an armchair NT? How many valence electrons belong to the one-dimensional (1d) unit-cell? The answer is $4N$ and not $2N$ as one might have expected! How long is the 1st Brillouin zone? Plot the $1d$ bandstructure for a $(10, 10)$ tube, i.e. $N = 10$ using Maple (or Mathematica). Since $N = 10$ there are 10 independent m values which are expected to give rise to 10 bands with energies $>= 0$ and 10 with $<= 0$. However, because $2N$ graphene unit-cells are cast into *one* armchair unit-cell, there are 20 such bands with $E > 0$ and $E < 0$, each. The bands corresponding to index m and $-m$ are independent and degenerate, provided $m \neq 0$ and $m \neq \pm N$. This can best be seen by

drawing the allowed $\vec{k}$ in reciprocal space, see Fig. 6. Again, I ask the question, is an armchair tube metallic or semiconducting? How large is the electric conductance of an ideal armchair nanotube with ideal contacts?

Figure 5: Bandstructure of a $(10, 10)$ armchair carbon nanotube. The shaded region is the 1. Brillouin zone. Note, each band is doubly degenerate, except for the ones crossing $E = 0$ and the ones with maximal and minimal energy. There are in total 40 bands.

If you still have fun, let us calculate the bandstructure of a so-called zig-zag tube. These tubes have wrapping vectors of the form $\vec{w} = N\vec{a}_1$ or vice versa $\vec{w} = N\vec{a}_2$ denoted as $(N, 0)$ or $(0, N)$ tubes, respectively. Calculate the 1d bandstructure of a $(9, 0)$ tube and of $(10, 0)$ tube. What is the main difference?

5 Expansion around $\vec{K}$

Since the Fermi-energy is located at the K-points, the low energy properties can be well described by expanding the wavefunctions around $\vec{K}$. We will first look at the energy eigenvalue problem, i.e. Eq. 15. We write: $\vec{k} = \vec{K} + \vec{\kappa}$ and $E(\vec{k}) = E(\vec{K}) + \epsilon(\vec{\kappa}) = \epsilon(\vec{\kappa})$. Now express the function $\alpha(\vec{k})$ as a linear expansion at $\vec{K}$. Then, instead of Eq. 15 one obtains the new eigenvalue equation:

$$\begin{pmatrix} \epsilon(\vec{\kappa}) & \frac{3\gamma_1 a_0}{2}(\kappa_x + i\kappa_y) \\ \frac{3\gamma_1 a_0}{2}(\kappa_x - i\kappa_y) & \epsilon(\vec{\kappa}) \end{pmatrix} \begin{pmatrix} b_1 \\ b_2 \end{pmatrix} = \begin{pmatrix} 0 \\ 0 \end{pmatrix} \tag{26}$$

Figure 6: Shown is the 1. Brillouin zone in reciprocal space. The lines are the allowed (and independent) $\vec{k}$ giving rise to the 1d-bandstructure of a $(10, 10)$ armchair carbon nanotube.

The dispersion relation is obtained by setting the determinant to zero:

$$\epsilon(\vec{\kappa}) = \pm \left(\frac{3\gamma_1 a_0}{2} \right) |\vec{\kappa}| \tag{27}$$

Hence, we find a very simple relation. The velocity of a wavepaket is given by $\vec{v} = \hbar^{-1}\partial\epsilon/\partial\vec{\kappa}$. It is idenpendent of direction and in magnitude given by:

$$v_F = \frac{3\gamma_1 a_0}{2\hbar} \tag{28}$$

The parameters are known: $a_0 = 1.42$ Å, $\gamma_1 = 2.9$ eV, and consequently $v_F \approx 10^6$ m/s. Using the velocity v_F we can write Eq. 27 in a much nicer form:

$$\epsilon(\vec{\kappa}) \; = \; \pm\hbar v_F |\vec{\kappa}| \tag{29}$$

It is interesting to have a look at the structure of the eigenvectors (b_1, b_2). Show that this vector can be written as:

$$(b_1, b_2) = \frac{1}{\sqrt{2}} \left(\pm e^{i\beta/2}, e^{-i\beta/2} \right) \tag{30}$$

where $\beta = arg(\kappa_x + i\kappa_y)$. $arg()$ denotes the angle of the complex vector $\kappa_x + i\kappa_y$. Recall that $b_{1,2}$ describe the amplitude of the p_z orbitals for the two carbon atoms in the unit-cell. In the following we would like to study matrix element of the form $\langle \phi_{\vec{\kappa_1}} | \phi_{\vec{\kappa_2}} \rangle$. Such matrix elements contain an overlap integral. If $b_{(1,2)}$ are chosen according to Eq. 30, then, one obtains for example

$$|\langle \phi | \phi \rangle|^2 = 1 + \gamma_0 cos(\beta) \tag{31}$$

Since $\gamma_0 \ll 1$, the second part can be neglected. Neglecting the orbital part, we can represent the wavefunction ϕ as a two-component vector with components b_1 and b_2, i.e. $\phi_\kappa^\pm = (b_1, b_2)$, where $\pm$ refers to the two possibilities. The $+$ sign correpsonds to states with $E > 0$ and the $-$ sign to those with $E < 0$. Prove the following set of relations:

$$\begin{aligned} |\langle\phi_{\vec{\kappa}}^+|\langle\phi_{\vec{\kappa}}^+\rangle|^2 &= 1 \\ |\langle\phi_{\vec{\kappa}}^-|\langle\phi_{\vec{\kappa}}^-\rangle|^2 &= 1 \\ |\langle\phi_{\vec{\kappa}}^+|\langle\phi_{-\vec{\kappa}}^-\rangle|^2 &= 1 \\ \langle\phi_{\vec{\kappa}}^+|\langle\phi_{-\vec{\kappa}}^+\rangle &= 0 \\ \langle\phi_{\vec{\kappa}}^-|\langle\phi_{-\vec{\kappa}}^-\rangle &= 0 \end{aligned} \tag{32}$$

One can also obtain the angle dependence easily:

$$\left|\langle\phi_{\vec{\kappa}_1}^p|\phi_{\vec{\kappa}_2}^q\rangle\right|^2 = \delta_{pq} cos^2(\Delta\beta/2) + (1-\delta_{pq}) sin^2(\Delta\beta/2)\,, \tag{33}$$

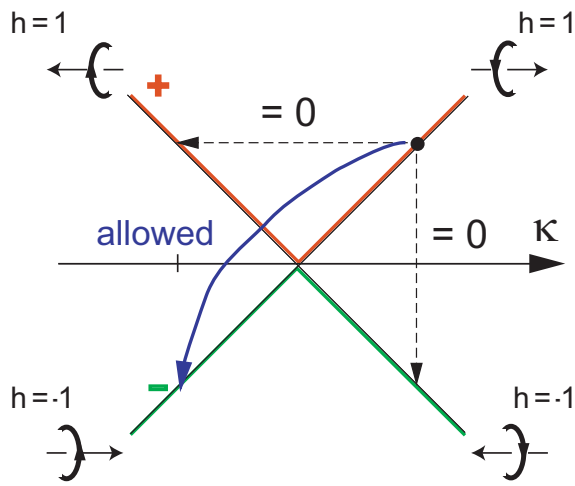

where $(p, q) \in \pm$ and $\Delta\beta = \beta_2 - \beta_1$. These selection-rules are important for transport in graphene and carbon nanotubes. For the latter, the former set of equations, Eq. 32, is particularly interesting. The result is schematically drawn in Fig. 7. The only allowed scattering

Figure 7: Selection rules for intra- and interband transitions in carbon nanotubes close to K. h denotes the 'helicity' of the pseudo-spin (see text). $+$ refers to the upper band ($E > 0$) and $-$ to the lower ($E < 0$).

processes is $(+, \kappa) \leftrightarrow (-, -\kappa)$. Though an interband transition, the direction of motion (and the velocity) is retained in this scattering process. Hence, this scattering does not introduce an electric resistance. Carbon nanotubes are therefore expected to have large mean-free paths and very low electric resistances, which is indeed observed.

There is a very interesting relation with spin physics. In fact, the two-component vector (b_1, b_2) can be considered a *pseudo-spin* in the spin-basis, in which σ_z (Pauli matrix) is diagonal. That is, $(1, 0)$ is the up-spin eigenstate and $(0, 1)$ the down-spin. The combinations $(\pm 1, 1)/\sqrt{2}$ are then eigenstates of σ_x with eigenvalues ± 1. These two pseudo-spins belong to states which propagate along the x-axis (see Eq. 30 for $\beta = 0$). Let us denote these two states as:

$$|\uparrow\rangle_x \text{ and } |\downarrow\rangle_x \,. \tag{34}$$

The pseudo-spin for a state with arbitrary wavevector $\vec{\kappa}$ is obtained by rotation about the z-axis with angle β. This rotation is described by

$$U_z(\beta) = \begin{pmatrix} e^{i\beta/2} & 0 \\ 0 & e^{-i\beta/2} \end{pmatrix} \tag{35}$$

Applying this to the states $|\uparrow\rangle_x$, $|\downarrow\rangle_x$ indeed gives the result of Eq. 30.

How do the wavefunctions look like in the vicinity of $\vec{K}$? The total wavefunction Ψ is the product of $\psi_{\vec{K}}$, $\phi_{\vec{\kappa}}$ and the slow-varying function $exp(i\vec{\kappa} \cdot \vec{x})$:

$$\Psi_{\vec{k}}(\vec{x}) = \psi_{\vec{K}}(\vec{x})\phi_{\vec{\kappa}}\, e^{i\vec{\kappa}\cdot\vec{x}}, \text{ with } \vec{k} = \vec{K} + \vec{\kappa} \tag{36}$$

This function is an approximation valid close to $\vec{K}$. It is a Bloch wavefunction and therefore obeys the Bloch equation

$$\Psi_{\vec{k}}(\vec{x} + \vec{R}) = e^{i\vec{k}\cdot\vec{R}}\, \Psi_{\vec{k}}(\vec{x}) \tag{37}$$

Using the pseudo-spin we may also write the wavefunction as:

$$\Psi_{\vec{k}}(\vec{x}) = \psi_{\vec{K}}(\vec{x})\, U_z(\beta) \left\{ e^{i\kappa_x x} |\uparrow \text{ or } \downarrow\rangle \right\} \tag{38}$$

The pseudo-spin is tight to the direction $\vec{\kappa}$, such that the spin is either parallel or antiparallel to $\vec{\kappa}$. Hence, these 'particle' have a well defined *helicity*. This is like 'neutrino' physics! The similarity goes even further, since the sign of the helicity is defined by the sign of the energy. For each 'particle' with $E > 0$ there is an 'antiparticle' with $E < 0$, but with reversed helicity. Unlike the neutrino, the 'particle' has positive helicity here! For further reading, see Paul McEuen et al. Phys. Rev. Lett. **83**, p5098 (1999).

6 Nanotube with a general wrapping vector

We will use the result of the previous section to derive the approximate bandstructure for carbon nanotubes (NTs) valid in the vicinity of the Fermi energy. The wrapping vector $\vec{w}$ is assumed to be

$$\vec{w} = n\vec{a}_1 + m\vec{a}_2 \,, \tag{39}$$

with n and m integers. This tube is denoted as an (n, m) tube. Decompose the wavevector $\vec{\kappa}$ into a component along the tube axis ($k_\parallel$) and one perpendicular to it ($k_\perp$). Accordingly:

$$\vec{\kappa} = k_\parallel \vec{e}_\parallel + k_\perp \vec{e}_\perp \text{ with } \vec{e}_\perp = \vec{w}/|\vec{w}| \tag{40}$$

Because of the periodic boundary condition around the tube circumference (i.e. direction $\vec{w}$), the transverse wavevector $k_\perp$ will be quantized. Use Eq. 37 to show that the allowed $k_\perp$ are given by:

$$k_{\perp,p} = 2\pi \frac{(m-n)/3 + p}{\pi d} \text{ where } \pi d = |\vec{w}| \tag{41}$$

Here $p \in \mathbf{Z}$ and d denotes the tube diameter. Next, use this result and the dispersion relation Eq. 29 to find the final result for the (approximate) one-dimensional bandstructure of carbon NTs:

$$\epsilon_p(k_\parallel) = \pm \frac{2\hbar v_F}{d} \sqrt{\left(\frac{m-n}{3} + p\right)^2 + \left(\frac{k_\parallel d}{2}\right)^2} \tag{42}$$

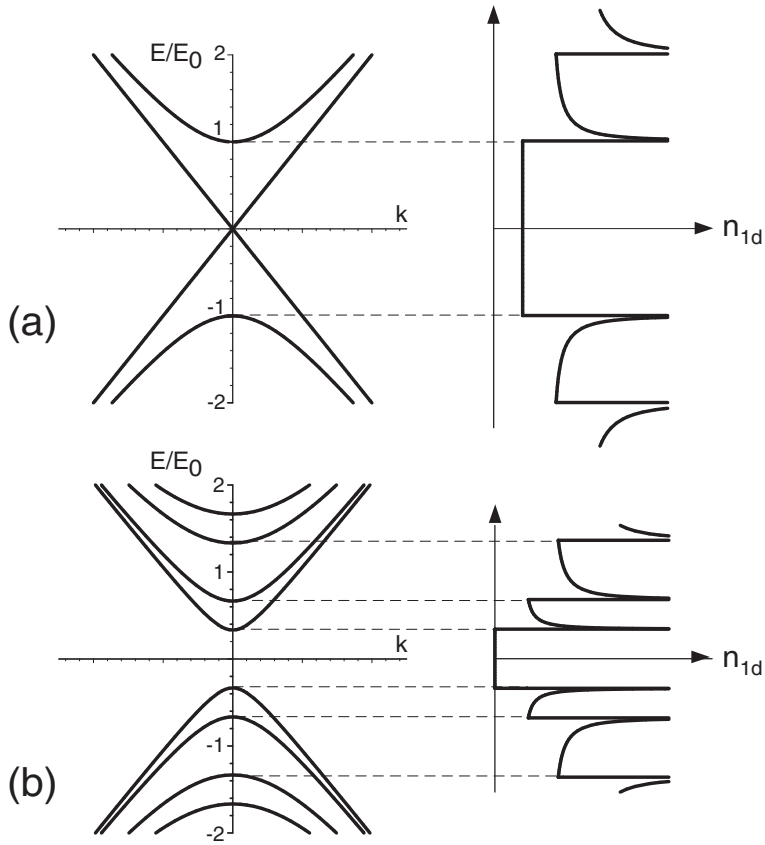

Discuss this bandstructure. When is a NT metallic and when is it semiconducting? How large is the bandgap? Draw the dispersion relations. The result is shown in Fig. 8.

If you are not exhausted yet, you may try to calculate the 1d-bandstructure for an arbitrary tube, i.e. a (N, M)-tube. Such a tube has the wrapping vector $\vec{w} = N\vec{a}_1 + M\vec{a}_2$. Now, one first need to calculate the unit vector $\vec{e}_\parallel$ directed along the tube axis. Furthermore, we need to know the 1d lattice constant, i.e. the length of one unit-cell of the 1d nanotube. This can be described by the unit-cell vector $\vec{a}_{1d} \propto \vec{e}_\parallel$:

$$\vec{a}_{1d} = \frac{(2M+N)\vec{a}_1 - (2N+M)\vec{a}_2}{GCD(2M+N, 2N+M)}, \tag{43}$$

where $GCD()$ denotes the greatest common divisor.

7 Closing remarks

If you have completed the whole programme yourself you can be very proud! You should now understand Bloch's theorem, the consequences of periodic boundary conditions, when a material is a metal or a semiconductor. Moreover, you have participated in a problem which is currently of great interest in research.

Figure 8: Approximate one-dimensional bandstructure of carbon nanotubes (left) and corresponding density-of-states (right). There are two kind of nanotubes: metallic and semiconducting one. A tube is metallic, if $(m-n) \in 3\mathbf{Z}$. The bandgap E_g of a semiconducting tube is inversely proportional to the diameter and equal to $E_g = 2E_0/3$, where $E_0 = 2\hbar v_F/d$.

8 Appendix

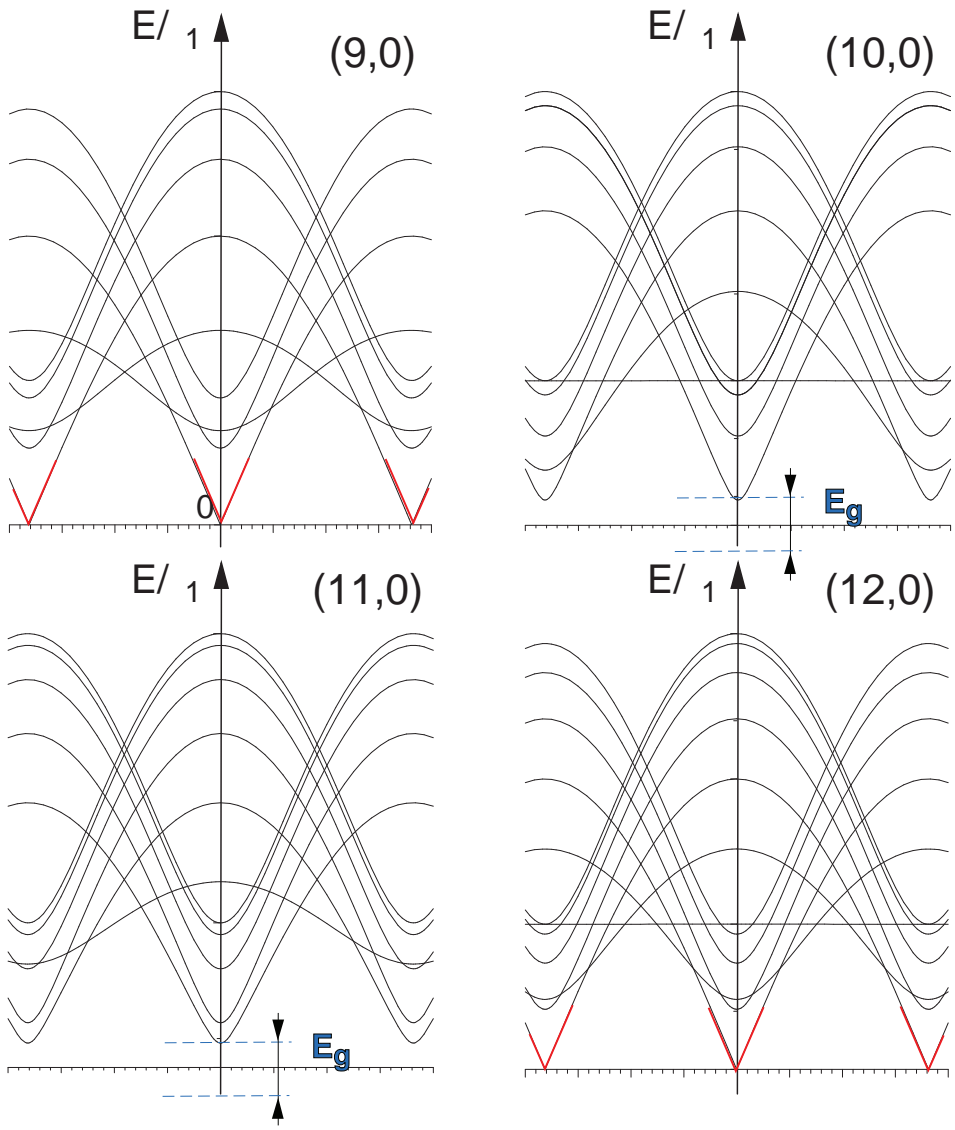

Figure 9: One-dimensional bandstructures of different zig-zag tubes. Only the 'upper' part for $E > 0$ is shown.

The occurence of bands with no dispersion at all (infinite mass !) may appear surprising. But looking again at the surface of the $2d$ bandstructure of graphene, one can indeed see directions for which $E = const$, see Fig. 10.

Figure 10: Again a plot of the banstructure of graphene. Indicated are special lines in $\vec{k}$-space for which the energy is constant.